Year 2 Maths Activity Mat

②

Section 1

Use the correct sign **< or >** to make these true:

10 ☐ 20 3 ☐ 8

Section 2

What are the missing numbers?

2	4	6		10		14	

Section 3

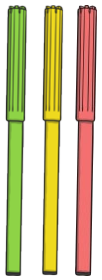

Zac has 12 new felt-tips. Harry has 8 more. How many felt-tips has Harry got?

☐

Section 4

Which number is the odd one out? Explain how you know.

16 **18**

10 **7**

.....

.....

Section 6

Dance class starts at 9 o'clock. The class lasts for an hour. What time will it finish?

☐

Section 5

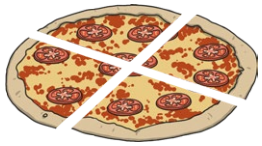

Jas eats half of the pizza. What fraction of the pizza is left?

☐

Section 7

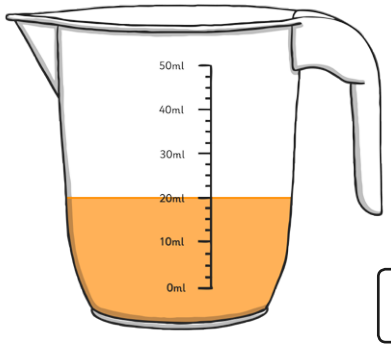

How much juice is in the jug?

☐

Section 8

Are these correct? If not, can you make them right?

11 + 4 = 20

20 – 15 = 9

13 + 7 = 20

Year 2 Maths Activity Mat: 2

Answers

Section 1

Use the correct sign **< or >** to make these true:

10 **<** 20 3 **<** 8

Section 2

What are the missing numbers?

2	4	6	**8**	10	**12**	14	**16**

Section 3

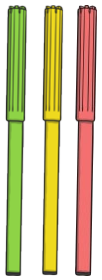

Zac has 12 new felt-tips. Harry has 8 more. How many felt-tips has Harry got?

20

Section 4

Which number is the odd one out? Explain how you know.

16 **18**

10 **7**

7 because it is an odd number.

Section 6

Dance class starts at 9 o'clock. The class lasts for an hour. What time will it finish?

10 o'clock

Section 5

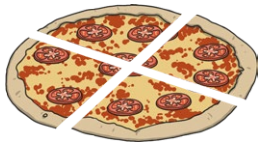

Jas eats half of the pizza. What fraction of the pizza is left?

$\frac{1}{2}$

Section 7

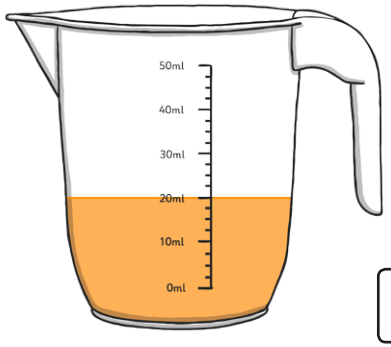

How much juice is in the jug?

20ml

Section 8

Are these correct? If not, can you make them right?

11 + 4 = 20

No, 11 + 4 = 15

20 – 15 = 9

No, 20 - 15 = 5

13 + 7 = 20

Yes

Year 2 Maths Activity Mat

②

Section 1

Use the correct sign **< or >** to make these true:

15 ☐ 20 13 ☐ 8

Section 2

What are the missing numbers?

0	5	10			25	30	

Section 3

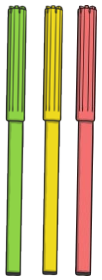

Billy has 34 football cards. Max has 22 more. How many cards has Max got?

☐

Section 4

Which number is the odd one out? Explain how you know.

18 **26**

15

82 **74**

.....

.....

Section 6

Dance class starts at half past 9. It takes half an hour to get there. What time does Kim need to set off, to get there on time?

☐

Section 5

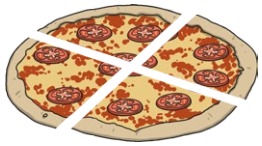

Kate eats $\frac{1}{4}$ of a pizza. What fraction of the pizza is left?

☐

Section 7

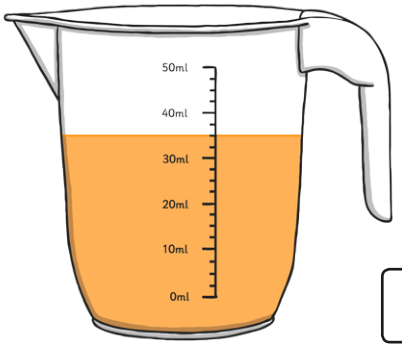

How much juice is in the jug?

☐

Section 8

Are these correct? If not, can you make them right?

12 + 52 = 74

106 – 13 = 91

48 – 15 = 33

Year 2 Maths Activity Mat: 2

Answers

Section 1

Use the correct sign **< or >** to make these true:

15 **<** 20 13 **>** 8

Section 2

What are the missing numbers?

0	5	10	**15**	**20**	25	30	**35**

Section 3

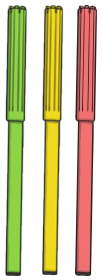

Billy has 34 football cards. Max has 22 more. How many cards has Max got?

56

Section 4

Which number is the odd one out? Explain how you know.

18 **26** **15** **82** **74**

15 because it is an odd number.

Section 6

Dance class starts at half past 9. It takes half an hour to get there. What time does Kim need to set off, to get there on time?

9 o'clock

Section 5

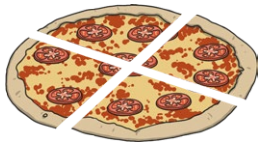

Kate eats $\frac{1}{4}$ of a pizza. What fraction of the pizza is left?

$\frac{3}{4}$

Section 7

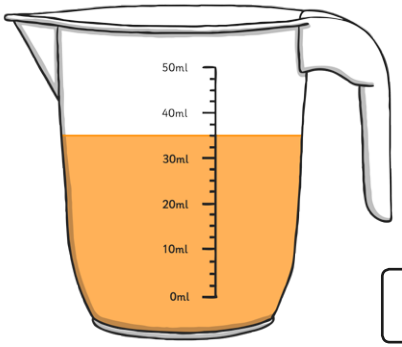

How much juice is in the jug?

35ml

Section 8

Are these correct? If not, can you make them right?

12 + 52 = 74

No, 12 + 52 = 64

106 – 13 = 91

No, 106 - 13 = 93

48 – 15 = 33

Yes

Year 2 Maths Activity Mat

②

Section 1

Use the correct sign **< or >** to make these true:

212 ☐ 120 103 ☐ 301

Section 2

What are the missing numbers?

21	18		12			3	0

Section 3

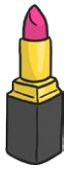

Hannah has 39 lipsticks.

Beth has 27 more. How many has Beth got?

☐

Section 4

Which number is the odd one out? Explain how you know.

140 **822** **214** **301** **996**

.....

.....

Section 6

Dance class starts at half past 9. It takes $\frac{3}{4}$ of an hour to get there. What time does Kim need to set off, to get there on time?

☐

Section 5

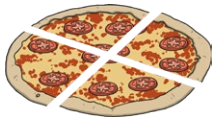

Pippa eats $\frac{1}{4}$ of a pizza. Her brother eats $\frac{2}{4}$ of the pizza. What fraction of the pizza is left?

☐

Section 7

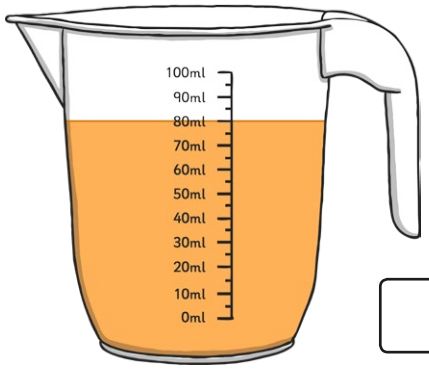

If one glass holds 40ml of juice, how many glasses of juice can be poured out?

☐

Section 8

Are these correct? If not, can you make them right?

119 + 21 = 138

67 – 42 = 25

98 – 39 = 54

Year 2 Maths Activity Mat: 2

Answers

Section 1

Use the correct sign **< or >** to make these true:

212 [>] 120 103 [<] 301

Section 2

What are the missing numbers?

21	18	**15**	12	**9**	**6**	3	0

Section 3

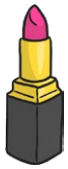

Hannah has 39 lipsticks.

Beth has 27 more. How many has Beth got?

66

Section 4

Which number is the odd one out? Explain how you know.

140 **822** **214** **301** **996**

301 because it is an odd number.

Section 6

Dance class starts at half past 9. It takes $\frac{3}{4}$ of an hour to get there. What time does Kim need to set off, to get there on time?

8:45/quarter to 9

Section 5

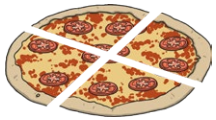

Pippa eats $\frac{1}{4}$ of a pizza. Her brother eats $\frac{2}{4}$ of the pizza. What fraction of the pizza is left?

$\frac{1}{4}$

Section 7

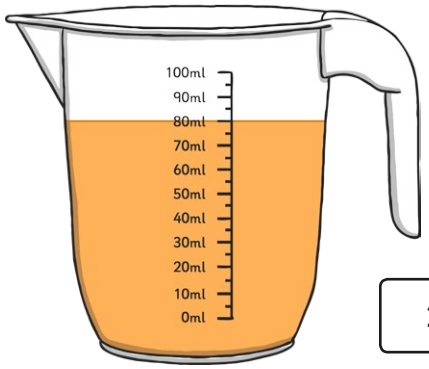

If one glass holds 40ml of juice, how many glasses of juice can be poured out?

2 glasses

Section 8

Are these correct? If not, can you make them right?

119 + 21 = 138

No, 119 + 21 = 140

67 – 42 = 25

Yes

98 – 39 = 54

No, 98 - 39 = 59